AGS 1 Name: _____ Period: _____ Date: _____

Assignment 8.7 Geometry Constructions & Congruence

Find the perimeter of each shape. Round lengths of sides to the hundredths place.

1.

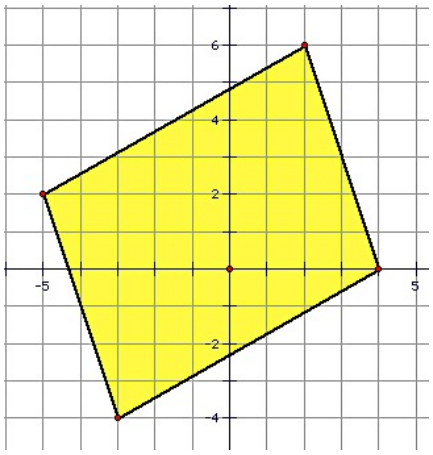

2.

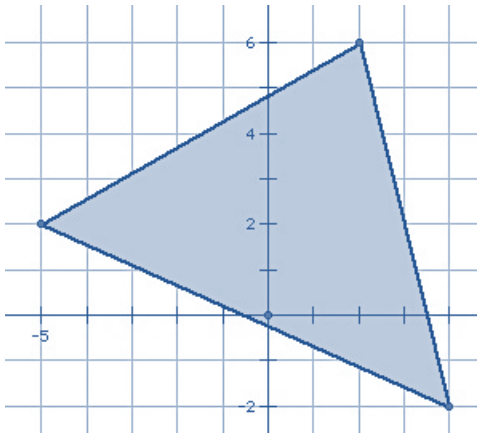

3.

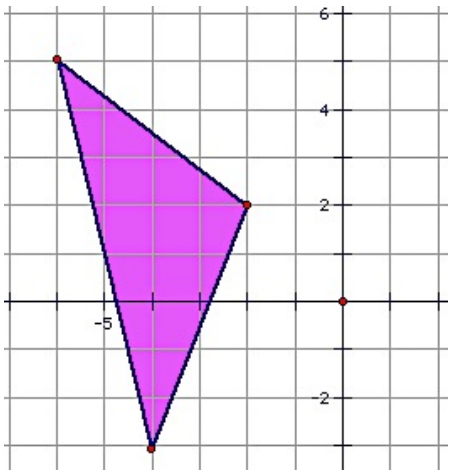

4.

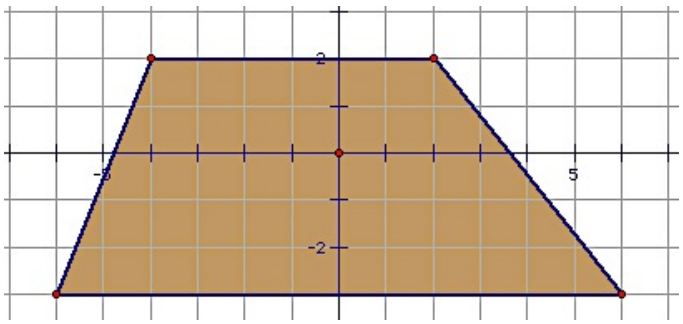

Write a basic proof for each of the given pairs of triangles.

5.

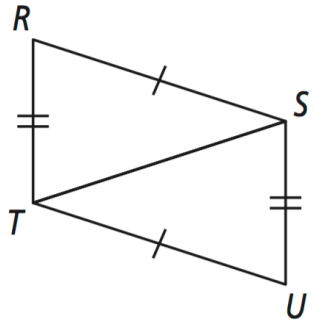

6.

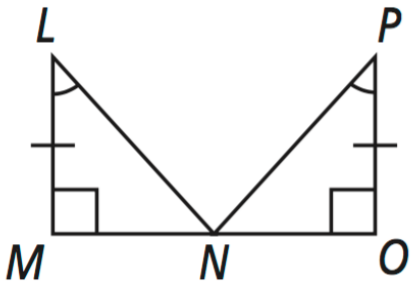

Refresh Your Memory

Write a linear equation from each set of given information.

7. Slope = $-\frac{1}{4}$ and point (12, 5)

8. Point (11, -3) and point (6, 2)

9. x-intercept: -2 and y-intercept: -3

10. Point (-10, 17) and point (13, 17)