AGS 1 Name: _____ Period: _____ Date: _____

Assignment 4.5 – Correlation

1. Match the following scatterplot with the correct correlation coefficient, then state if the direction is positive or negative and if the strength is strong, moderate, or weak.

a) 0.05 b) 0.97 c) –0.94 d) –0.49 e) 0.68 f) –0.25

i)

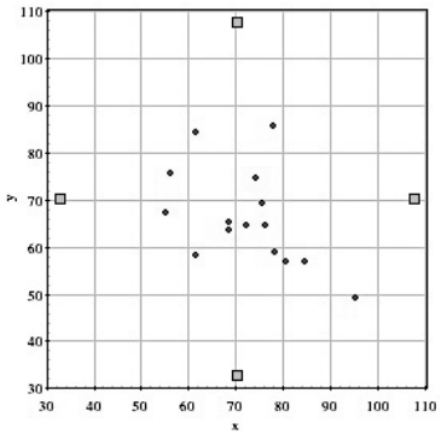

ii)

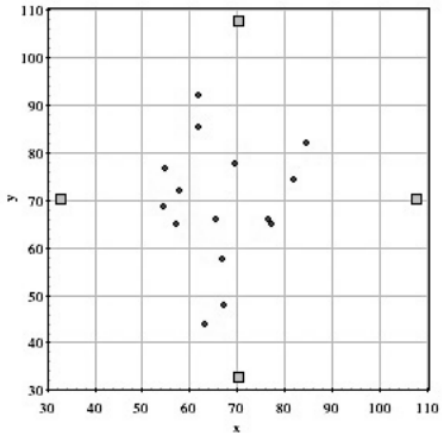

iii)

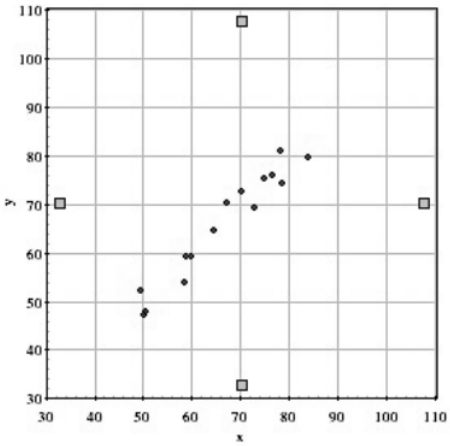

iv)

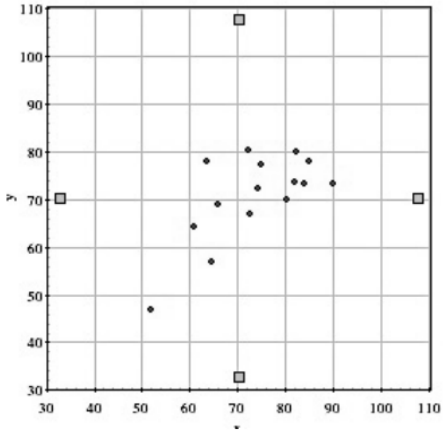

v)

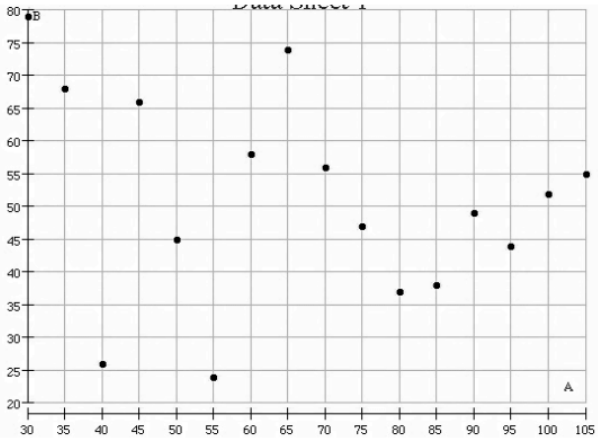

vi)

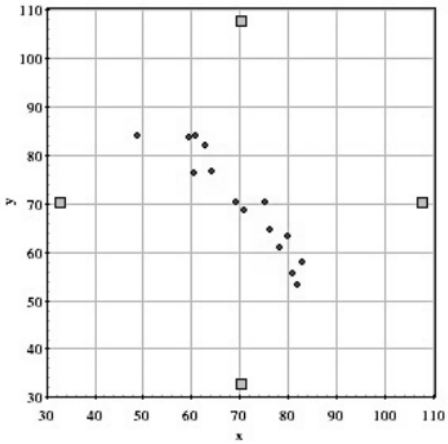

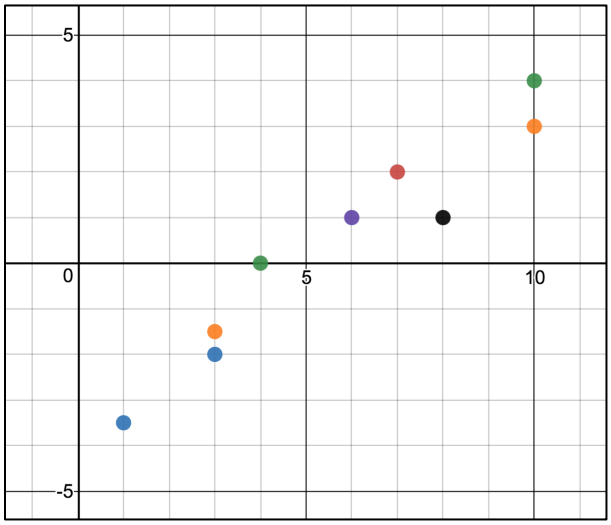

Examine the scatterplot below.

2. Predict the possible y-intercept and slope for the line you imagined.

   a. y-intercept: _____

   b. slope: _____

3. Sketch the line of best fit.

Refresh your memory

4.

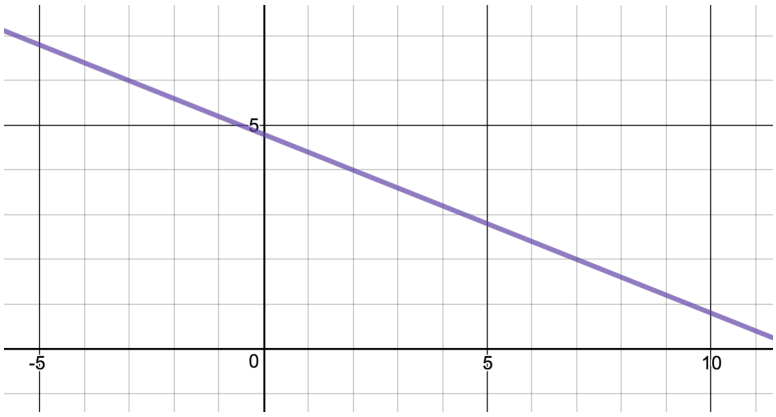

Write an equation from the graph.

5. Find the equation that pass through (2, 4) and (-3, 6).